BITSAT Sample Paper:-

Total 150 questions

Mathematics:-

1. The solution of the inequality $\frac{2x - 5}{|x - 3|} > -1$ is

(1) $(2, \infty)$ **(2)** $\left(\frac{8}{3}, \infty\right)$

(3) $(3, \infty)$ **(4)** $(2, 3)$

2. If $\frac{7x - 11}{(x - 1)(x - 2)} \equiv \frac{A}{x - 1} + \frac{B}{x - 2}$, then $A - B =$

(1) 7 **(2)** -1 **(3)** 12 **(4)** 1

3. The number of integral solutions of $x^2 - 10x + 21 \leq 0$ and $x^2 - 4x > 0$ is

(1) 3 **(2)** 4

(3) 2 **(4)** infinite

4. The sum of the integers from 1 to 100

(1) 3000 **(2)** 3050 **(3)** 3500 **(4)** 3650

5. If the coefficient of the rth and $(2r + 5)^{th}$ terms of the expansion of $(1 + x)^{15}$ are equal, r =

(1) 4 **(2)** 6 **(3)** 7 **(4)** 3

6. Let $E = 2 \sin^2 x - \cos 2x$. Then for all values of x

(1) $-1 \le E \le 3$ **(2)** $0 \le E \le 2$

(3) $-1 \le E \le 1$ **(4)** None of these

7. The number of ways in which 20 mangoes may be distributed among 5 children, so that each child gets at least one mango is

(1) ${}^{20}C_4$ **(2)** ${}^{19}C_4$ **(3)** ${}^{24}C_3$ **(4)** ${}^{19}C_5$

8. The number of divisors of N = 38808 can have (excluding 1 and N) is

(1) 70 **(2)** 72 **(3)** 71 **(4)** 12

9. If $\cos x - i \sin 2x$ and $\sin x - i \cos 2x$ are conjugates of each other, then

(1) $x = n\pi$

(2) $x = 0$

(3) $x = (2n + 1)\frac{\pi}{2}$

(4) no value of x exists

10. The equation of the lines joining the origin to the points of intersection of the line $3x + y = 12$ intercepted between the axes of coordinates are

(1) $y = \frac{1}{2}x$ and $y = x$

(2) $y = x$ and $y = -x$

(3) $y = \frac{3}{2}x$ and $y = 6x$

(4) none of these

11. The point $(4, -3)$ with respect to the ellipse $4x^2 + 5y^2 = 1$

(1) lies on the curve

(2) lies outside the curve

(3) lies inside the curve

(4) is the focus

12. The coordinates of the point where the line joining A(3, 4, 1) and B(5, 1, 6) crosses the xy-plane are

(1) $\left(\frac{13}{5}, \frac{23}{5}, 0\right)$ **(2)** $\left(\frac{13}{5}, -\frac{23}{5}, 0\right)$ **(3)** $\left(-\frac{13}{5}, \frac{23}{5}, 0\right)$ **(4)** none of these

13. $\lim_{x \to \infty} \left(x - \sqrt{x^2 + x}\right) =$

(1) $\frac{1}{2}$ **(2)** 1 **(3)** $-\frac{1}{2}$ **(4)** 0

14. If $f(x) = 1 + 2 \sin x + 2 \cos^2 x$, $0 \le x \le \frac{\pi}{2}$, then f(x) is

(1) least at $x = \frac{\pi}{2}$

(2) greatest at $x = \frac{\pi}{2}$

(3) least at $x = \frac{\pi}{3}$

(4) greatest at $x = \frac{\pi}{3}$

15. The solution of the differential equation $\frac{dy}{dx} + \frac{y}{x} = x^2$ is

(1) $4xy = x^4 + c$ **(2)** $xy = x^4 + c$

(3) $4xy + x^4 = c$ **(4)** $xy + x^4 = c$

16. A solution of $\sqrt{x^2 + 9} + \sqrt{x^2 - 9} = 4 + \sqrt{3x}$ is

(1) 4 **(2)** 5 **(3)** 25 **(4)** $\sqrt{5}$

17. The value of 'a' for which the roots α, β of the equation $2x^2 + 6x + a = 0$ satisfies the condition $\frac{\alpha}{\beta} + \frac{\beta}{\alpha} < 2$ is

(1) $a > \frac{9}{2}$ **(2)** $a < 0$

(3) $a > 0$ **(4)** none of these

18. If a, b, c are in G.P., then $\log_a x$, $\log_b x$, $\log_c x$ are in

(1) A.P. **(2)** H.P.

(3) G.P. **(4)** none of these

19. If R and R′ are symmetric relation (not disjoint) on a set A, then the relation $R \cap R'$ is

(1) reflexive **(2)** symmetric

(3) transitive **(4)** none of these

20. If A = {1, 2, 3}, B = {3, 8}, then $(A \cup B) \times (A \cap B) =$

(1) {(3, 1), (3, 2), (3, 3), (3, 8)}

(2) {(1, 3), (2, 3), (3, 3), (8, 3)}

(3) {(1, 2), (2, 2), (3, 3), (8, 8)}

(4) {(8, 3), (8, 2), (8, 1), (8, 8)}

21. The mean deviation of the numbers 3, 4, 5, 6, 7 is

(1) 0 **(2)** 25 **(3)** 5 **(4)** 1.2

22. For $2 \le r \le n$, ${}^{n}C_r + {}^{2n}C_{r-1} + {}^{n}C_{r-2} =$

(1) ${}^{(n+1)}C_{r-1}$ **(2)** $2 \cdot {}^{(n+1)}C_{r+1}$

(3) $2 \cdot {}^{(n+2)}C_r$ **(4)** ${}^{(n+2)}C_r$

23. The coefficient of x^k, $(0 \le k \le n)$ in the expansion of
$E = 1 + (1 + x) + (1 + x)^2 + \ldots + (1 + x)^n$
is equal to

(1) ${}^{(n+1)}C_{k+1}$ **(2)** ${}^{n}C_k$

(3) ${}^{(n+1)}C_{n+k}$ **(4)** ${}^{n}C_{n-k-1}$

24. If $\begin{vmatrix} 6i & -3i & 1 \\ 4 & 3i & -1 \\ 20 & 3 & i \end{vmatrix} = x + iy$, then

(1) $x = 3, y = 1$ **(2)** $x = 1, y = 3$

(3) $x = 0, y = 3$ **(4)** $x = 0, y = 0$

25. The inverse of a symmetric matrix is

(1) skew-symmetric

(2) symmetric

(3) diagonal matrix

(4) unit matrix

26. The value of
$\tan 20° + \tan 40° + \sqrt{3} \tan 20° \tan 40° =$

(1) $\sqrt{3}$ **(2)** $\frac{\sqrt{3}}{2}$

(3) $\frac{\sqrt{3}}{4}$ **(4)** none of these

27. The value of $\cos^{-1}\left(-\cos\frac{2\pi}{3}\right)$ is equal to

(1) $\frac{\pi}{4}$ **(2)** $\frac{\pi}{2}$ **(3)** $\frac{\pi}{3}$ **(4)** $-\frac{\pi}{4}$

28. The general solution of the equation $3\cos^2 x - 10\cos x + 3 = 0$ is

(1) $2n\pi + \cos^{-1} 3$

(2) $n\pi + \cos^{-1}\left(\frac{1}{3}\right)$

(3) $2n\pi \pm \cos^{-1}\left(\frac{1}{3}\right)$

(4) $n\pi \pm \cos^{-1}\left(\frac{1}{3}\right)$

29. If $|z| = 2$, then $\frac{4 + z}{1 + \bar{z}}$ is equal to

(1) z **(2)** $\bar{z}$ **(3)** $2z$ **(4)** $z + \bar{z}$

30. The angle between the tangents from the origin to the circle $(x - 7)^2 + (y + 1)^2 = 2$ is

(1) $\frac{\pi}{3}$ **(2)** $\frac{\pi}{4}$ **(3)** $\frac{\pi}{2}$ **(4)** $\frac{\pi}{6}$

31. The directrix of the parabola $4x = y^2 - 2y$ has the equation

(1) $4x - 1 = 0$ **(2)** $4x + 5 = 0$

(3) $4x - 5 = 0$ **(4)** $4y + 5 = 0$

32. Let $\overline{OA} = \hat{i} + 3\hat{j} - 2\hat{k}$ and $\overline{OB} = 3\hat{i} + \hat{j} - 2\hat{k}$. The vector $\overline{OC}$ bisecting the angle AOB, where C lies on AB is

(1) $2(\hat{i} + \hat{j} + \hat{k})$ **(2)** $2(\hat{i} + \hat{j} - \hat{k})$

(3) $\hat{i} + \hat{j} - \hat{k}$ **(4)** $\hat{i} + \hat{j} + \hat{k}$

33. If $y = \sin^{-1}\sqrt{1 - x} + \cos^{-1}\sqrt{x}$, then $\frac{dy}{dx} =$

(1) $\frac{-1}{\sqrt{x(1 - x)}}$ **(2)** $\frac{1}{\sqrt{x(1 - x)}}$

(3) $\frac{1}{x(1 - x)}$ **(4)** $\frac{1}{x(1 + x)}$

34. The curve $y + x = e^{xy}$ has a vertical tangent at the point

(1) (1, 1) **(2)** (1, 0)

(3) (0, 1) **(4)** at no point

35. $\int_0^{\pi/2} \frac{\cos x}{(1 + \sin x)(2 + \sin x)} dx =$

(1) $\log_e \frac{1}{3}$ **(2)** $\log_e \frac{1}{2}$

(3) $\log_e \frac{4}{3}$ **(4)** $\log_e \frac{3}{4}$

36. The product of 11, 101, 10001 is

(1) 1000001 **(2)** $\frac{10^6 - 1}{9}$

(3) $\frac{10^8 - 1}{9}$ **(4)** $\frac{10^5 - 1}{9}$

37. The sum of n terms of two A.P. series are in the ratio (n + 1) : (n + 3). Then the ratio of their 4th terms is

(1) $\frac{3}{4}$ **(2)** $\frac{1}{2}$ **(3)** $\frac{4}{5}$ **(4)** $\frac{1}{3}$

38. The expression $a^{\frac{\log(\log a)}{\log a}}$ where all the logarithms are to the base b is equal to

(1) $\log_a (ab)$ **(2)** $\log_b (ab)$

(3) $\log_b a$ **(4)** $\log_a b$

39. ${}^{n}C_n + {}^{(n+1)}C_n + {}^{(n+2)}C_n + \ldots + {}^{(n+m)}C_n + {}^{(n+m+1)}C_n =$

(1) ${}^{(n+m+1)}C_n$ **(2)** ${}^{(n+m+1)}C_{n+1}$

(3) ${}^{(n+m+2)}C_{n+1}$ **(4)** ${}^{(n+m+2)}C_{m+1}$

40. If $f(x, y) = \begin{vmatrix} 1 & 1 & 1 \\ 1 & 1+x & 1 \\ 1 & 1 & 1+y \end{vmatrix}$, then f(x, y) is

(1) divisible by x

(2) not divisible by x

(3) not divisible by y

(4) divisible by (1 + x)

41. If in a ΔABC, $a^2 + b^2 + c^2 = ca + ab\sqrt{3}$, then the triangle

(1) is equilateral

(2) is right-angled isosceles

(3) has angles 30°, 60° and 90°

(4) none of these

42. At most n books are to be selected from (2n + 1) books. If a student can select at least one book in 1023 ways, then n =

(1) 3 **(2)** 6 **(3)** 5 **(4)** 7

43. Among the complex numbers, z satisfies the condition $|z + 1 - i| \le 1$. Then the number having the least positive argument is

(1) $1 - i$ **(2)** $-1 + i$ **(3)** $-i$ **(4)** i

44. Four persons are chosen at random from a group containing 3 men, 2 women and 4 children. The probability that the group contain exactly 2 children is

(1) $\frac{1}{21}$ **(2)** $\frac{2}{7}$ **(3)** $\frac{10}{21}$ **(4)** $\frac{5}{21}$

45. The values of x for which the angle between $\overline{a} = 2x^2\hat{i} + 4x\hat{j} + \hat{k}$ and $\overline{b} = 7\hat{i} - 2\hat{j} + x\hat{k}$ is obtuse and the angle between $\overline{b}$ and the x-axis is acute and less than $\frac{\pi}{6}$ are

(1) $x < 0$ or $x > \frac{1}{2}$ **(2)** $0 < x < \frac{1}{2}$

(3) $\frac{1}{2} < x < 15$ **(4)** $x < \sqrt{\frac{37}{3}}$

46. Which of the following is optically active?

(1) stretched polymer sheet

(2) silvered glass

(3) calcite

(4) quartz

47. In the He-Ne laser the role of the He-atom is

(1) to emit the red light

(2) to control the output

(3) to control the wavelength

(4) to effect population inversion between the Ne levels

48. The part of a transistor, which is heavily doped to produce a large number of majority carriers, is

(1) base **(2)** emitter

(3) collector **(4)** none of these

49. The double-slit electron interference pattern appears when a large number of electrons are accumulated at the screen. According to the quantum theory, the interference pattern appears

(1) only if a beam of electrons are in transit so that one part of the beam goes through one slit and another part through the other

(2) even if one electron at a time is in transit, but an electron goes through one of the two slits only

(3) even if one electron at a time is in transit, but an electron goes through both the slits at once

(4) the consideration of an electron at a time in transit is not physically possible

50. With what aspects of radiation is the equantion $\log \lambda = \log R + B$ associated?

(1) characteristic X-rays

(2) black body radiation

(3) α-emission

(4) Compton effect

51. End of glass tube becomes round on heating due to

(1) surface tension **(2)** viscosity

(3) gravity **(4)** friction

52.

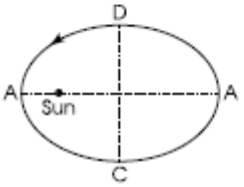

The earth revolves round the sun in an elliptical orbit with sun at one of the foci as shown in **Figure**. The orbital speed of the earth is maximum near the point

(1) C **(2)** D **(3)** A **(4)** B

53.

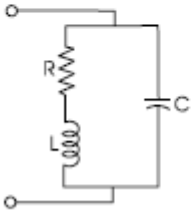

At resonance, the parallel circuit of **Figure** constituted by an iron cored coil and a capacitor behaves like

(1) an open circuit

(2) a short circuit

(3) a pure resistance of value R

(4) a pure resistor of value much higher than R

54. Fundamental forces are thought to arise due to exchange of some mediating particles. The range of force R_o depends on mass m of mediating particle in the following way

(1) $R_o \propto m$ **(2)** $R_o \propto \sqrt{m}$

(3) $R_o \propto \frac{1}{\sqrt{m}}$ **(4)** $R_o \propto \frac{1}{m}$

55. In a p-n-junction photo cell, the value of the phtoelectromotive force produced by monochromatic light is proportional to

(1) the barrier voltage at the p-n junction

(2) the intensity of the light falling on the cell

(3) the frequency of light falling on the cell

(4) the voltage applied at the p-n junction

56. When an alpha particle approaches a nucleus, the trajectory of the scattered alpha particle is

(1) a hyperbola **(2)** a parabola

(3) an ellipse **(4)** a circle

57.

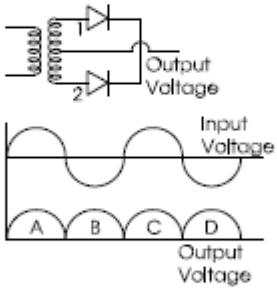

A full wave rectifier circuit along with the input and output voltages is shown in the **Figure**. The contribution to output voltage from diode-2 is

(1) A, C **(2)** B, D **(3)** B, C **(4)** A, D

58. If $E_C = 20 \sin 10^6 \pi t$ and $E_m = 12 \sin 500 \pi t$ are carrier and modulating signal, then the modulation index is

(1) 60% **(2)** 40% **(3)** 50% **(4)** 56%

59. When the two frequencies are identical in small oscillations, the system is known as

(1) resonance **(2)** oscillator

(3) degenerate **(4)** linear

60. For detecting light intensity, we use

(1) photodiode in reverse bias

(2) photodiode in forward bias

(3) LED in reverse bias

(4) LED in forward bias

61. If elements of principal quantum number n > 4 were not allowed in nature, the number of possible elements will be

(1) 4 **(2)** 32 **(3)** 60 **(4)** 64

62. Modulation is the process of changing some characteristics of high frequency carrier wave in accordance with the audio frequency signal. The characteristic most commonly changed is

(1) amplitude **(2)** velocity

(3) intensity **(4)** all of these

63. In Compton effect experiment, photons of energy hν are incident on a target material of atomic number Z. The change in wavelength can be seen more easily if

(1) v is in visible region and Z is small

(2) v is in X-ray region and Z is small

(3) v is in X-ray region and Z is large

(4) v is in visible region and Z is large

64. A semiconductor is cooled from T_1 K to T_2 K. Its resistance

(1) will decrease

(2) will increase

(3) will first decrease and then increase

(4) will not change

65. The probable energy of electrons at absolute zero is called

(1) fermi energy (2) emission energy

(3) work function (4) potential energy

66. Plasma is a cloud of

(1) α-particle

(2) neutrino

(3) completely ionized matter

(4) uncharged particles

67. Why is an ammonia maser not useful in communication?

(1) Because it has low power

(2) Because its frequency is not convenient

(3) Because the frequency is not stable

(4) Because it is not continuous

68. In an n-p-n transistor the collector current is 24 mA. If 80% of electrons reach collector its base current in mA is

(1) 36 mA (2) 26 mA

(3) 16 mA (4) 6 mA

69. The total power content of an AM wave is 2.64 kW at a modulation factor 80%. The power contents of

(i) carrier, and
(ii) each sideband are respectively

(1) 2000 W, 2000 W

(2) 2000 W, 320 W

(3) 320 W, 320 W

(4) 640 W, 320 W

70. If we dip in water, capillary tubes of different radii r, then height h to which water will rise is such that

(1) $\frac{h}{r}$ = constant (2) hr = constant

(3) $\frac{h}{r^2}$ = constant (4) hr^2 = constant

71. The modulation index of an FM carrier having a carrier swing (S) of 100 kHz and a modulating signal of 5 kHz is

(1) 5 (2) 10 (3) 2 (4) 4

72. Two equal resistances each of 100 Ω ± 1% (standard deviation) are connected in parallel. The standard deviation of the parallel combination will be

(1) 0.5 % (2) $\frac{1}{\sqrt{2}}$% (3) $\sqrt{2}$% (4) 2%

73.

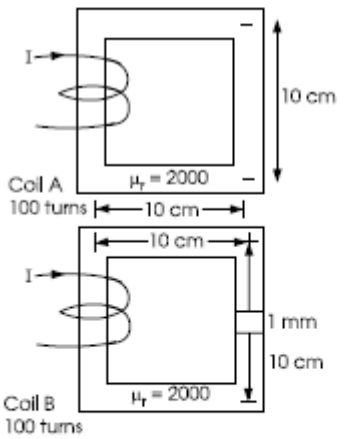

The flux linkage of

(1) coil A is greater than in B

(2) both the coils are same

(3) coil A is less than in B

(4) coils A and B are uniform throughout

74. March list I with list II and select the correct answer from the codes given below the lists:

List I	List II
(a) Hartley	(p) Low frequency oscillator
(b) Wien-Bridge	(q) High frequency oscillator
(c) Crystal	(r) Stable frequency oscillator
	(s) Relaxation oscillator
	(t) Negative resistance oscillator

Codes

(1) (a – q) (b – p) (c – r)

(2) (a – p) (b – r) (c – s)

(3) (a – p) (b – t) (c – q)

(4) (a – r) (b – s) (c – p)

75. In a certain 2-input logic gate, when A = 0, B = 0, then C =1 and when A = 0, B = 1 then again C = 1. It must be ..... gate.

(1) XOR **(2)** AND

(3) NAND **(4)** NOR

76. In the frame of reference of a rotating turntable, an insect of mass m is moving radially outwards (+ x direction) with a speed v. If the turntable is rotating with a constant angular velocity ωk in the vertically upward direction, the net pseudo force on the insect, when it is at a distance from the axis of the turntable is given by

(1) $im\omega^2 r + 2\,jm\omega v$

(2) $im\omega^2 r - 2\,jm\omega v$

(3) $-im\omega^2 r + 2\,jm\omega v$

(4) $im\omega^2 r$

77. Adiabatic demagnetization of a substance

(1) decrease the temperature

(2) increase the temperature

(3) increase the volume

(4) decrease the volume

78. A p-n junction diode cannot be used

(1) as a rectifier.

(2) for converting light energy to electrical energy.

(3) for getting light radiation.

(4) for increasing the amplitude of an AC signal.

79. If two meters X and Y require 40 mA and 50 mA respectively to give full scale deflection, then

(1) X is more sensitive

(2) Y is more sensitive

(3) both X and Y are equally sensitive

(4) it would not be possible to assess the sensitivity on the basis of given data

80. In regard to a p-type semiconductor, consider the following statements.

(i) Holes are the majority carriers.

(ii) At room temperature, electron concentration equals the donor concentration.

(iii) Electron density changes with temperature.

(iv) Electron concentration is greater than the carrier concentration in the intrinsic semiconductor at the same temperature.

Of these, the only true statements are

(1) (i), (ii) **(2)** (i), (iii)

(3) (ii), (iv) **(4)** (iii), (iv)

81. Zener diode is used in regulated power supply for providing

(1) reference voltage

(2) load

(3) control of output voltage

(4) control of output current

82. Match List I with List II and select the correct answer from the codes given below the lists:

List I	List II
(a) VLF communication	(p) Stratosphere scattering
(b) HF communication	(q) Reflection in ionosphere
(c) Microwave communication	(r) Ground wave
(d) mm wave comunication	(s) Line of sight propagation

Codes

(1) (a – p) (b – q) (c – r) (d – s)

(2) (a – s) (b – p) (c – r) (d – p)

(3) (a – r) (b – q) (c – s) (d – p)

(4) (a – q) (b – s) (c – r) (d – p)

83. Bandwidth of colour television transmission channel in India is of

(1) 100 kHz **(2)** 1 MHz

(3) 7 MHz **(4)** 10 MHz

84. Efficiency of a HW rectifier is nearly

(1) 80% **(2)** 60% **(3)** 40% **(4)** 20%

85. A frequency modulator has a sensitivity of 20 kHz/V. If the rated system deviation is 75 kHz, what is the maximum allowable modulating signal voltage?

(1) 5 V

(2) 7.5 V

(3) 3.75 V

(4) none of the above

Chemistry

86. The radius ratio of I, II and III orbit of He^+, $r_1 : r_2 : r_3$ is respectively

(1) 1 : 2 : 3 **(2)** 1 : 4 : 9

(3) 9 : 4 : 1 **(4)** 3 : 2 : 1

87. The quantum numbers of valence electron of $_{19}K$ is

(1) 3, 0, 0, $+\frac{1}{2}$ **(2)** 3, 1, +1, $-\frac{1}{2}$

(3) 3, 2, +2, $+\frac{1}{2}$ **(4)** 4, 0, 0, $-\frac{1}{2}$

88. Correct order of ionic character of silver halides is

(1) AgCl > AgF > AgBr > AgI

(2) AgF > AgCl > AgBr > AgI

(3) AgI > AgBr > AgCl > AgF

(4) AgF > AgI > AgBr > AgCl

89. Which is the correct statement among the following?

(1) Peroxide ion has a bond order 2 while O_2 has a bond order 1.

(2) Peroxide ion has a longer and weaker bond than O_2.

(3) Peroxide ion and O_2 are paramagnetic.

(4) Bond length of peroxide ion is stronger than O_2.

90. Correct order of hydrolysis is

(1) $CCl_4 < AlCl_3 < SiCl_4 < PCl_5$

(2) $PCl_5 < AlCl_3 < CCl_4 < SiCl_4$

(3) $AlCl_3 < PCl_5 < CCl_4 < SiCl_4$

(4) $CCl_4 < AlCl_3 < PCl_5 < SiCl_4$

91. Correct IUPAC name of the complex $[Cr(H_2O)_4Br_2]Br \cdot 2H_2O$ is

(1) Dibromotetraaquachromium(II) bromide diaqua

(2) Tetraaquadibromochromium(III) bromide dihydrate

(3) Tetraaquadibromochromium(III) hydrate bromide

(4) Tetraaquadibromochromium(III) bromide

92. Match the List I with List II and select the correct answer using the codes given below the list:

	List I		List II
(A)	Peroxide	(P)	Fe_3O_4
(B)	Suboxide	(Q)	C_3O_2
(C)	Mixed oxide	(R)	KO_2
(D)	Superoxide	(S)	BaO_2
		(T)	MnO_2

Codes

	A	B	C	D
(1)	R	Q	T	S
(2)	S	R	P	Q
(3)	P	Q	R	S
(4)	S	Q	P	R

93. A substance will be deliquescent, if its vapour pressure is

(1) equal to the atmospheric pressure.

(2) equal to that of water vapour in air.

(3) lesser than that of water vapour in air.

(4) greater than that of water vapour in air.

94. In Arrhenius equation, $k = Ae^{-E_a/RT}$, the factor $e^{-E_a/RT}$ is known as

(1) frequency factor

(2) activation factor

(3) pre-exponential factor

(4) Boltzmann factor

95. For the reaction,

$$2NO_{2(g)} \underset{k_2}{\overset{k_1}{\rightleftharpoons}} N_2O_{4(g)},$$

the rate of reaction is equal to

(1) $\frac{k_1}{k_2}[NO_2]^2$

(2) $2k_1[NO_2]^2 - 2k_2[N_2O_4]$

(3) $k_1[NO_2]^2 - k_2[N_2O_4]$

(4) $[2k_1 - k_2][NO_2]$

96. Which of the following statement/s is/are correct?

(1) Faraday is defined as the charge carried by 1 mole of electron.

(2) $1\ F = 6.023 \times 10^{23} \times 1.602 \times 10^{-19}\ C$

(3) Faraday is the quantity of electricity required to decompose or to liberate 1 gram equivalent of a substance.

(4) All statements are correct.

97. Under what conditions ΔH is equal to ΔU, when

(1) the reaction does not involve any gaseous substance.

(2) the reaction does not involve any change in volume of reactant and product ($\Delta V = 0$).

(3) there is no change in the number of moles of products and reactants ($\Delta n = 0$).

(4) all of these

98. Match the List I with List II and select the correct answer using the codes given below the list:

List I	List II
(A) P_c	(P) 3b
(B) V_c	(Q) $\frac{8a}{27Rb}$
(C) T_c	(R) $\frac{a}{27b^2}$
	(S) $\frac{a}{bR}$

Codes

	A	B	C
(1)	P	R	S
(2)	R	Q	P
(3)	R	P	Q
(4)	S	R	Q

99. The temperature to which a gas must be cooled for liquefaction by applying pressure is known as

(1) Boyle's temperature

(2) critical temperature

(3) transition temperature

(4) inversion temperature

100. A certain quantity of current on passing through electrolytic baths containing $AgNO_3$, $FeSO_4$ and $CrCl_3$ in series, and 'x' moles of chromium metal is deposited. The ratio of moles of Ag and Fe is deposited in the ratio of

(1) x, 2x **(2)** 3x, 2x

(3) 3x, $\frac{3x}{2}$ **(4)** x, x

101. The aromatic species among the following is

(1) 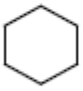

(2) 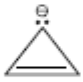

(3) 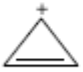

(4) 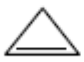

102. The correct energy gradation of different conformers is

(1) skew > staggered > eclipsed

(2) skew > eclipsed > staggered

(3) eclipsed > skew > staggered

(4) staggered > skew > eclipsed

103. Correct order of nucleophilicity is

(1) $CH_3^- > NH_2^- > OH^- > F^-$

(2) $CH_3^- > OH^- > F^- > NH_2^-$

(3) $F^- > NH_2^- > OH^- > CH_3^-$

(4) $F^- > OH^- > NH_2^- > CH_3^-$

104. Which of the following reactions does not yield an alkyl halide?

(1) $C_2H_5OC_2H_5 + PCl_5 \longrightarrow$

(2) $C_2H_5OC_2H_5 + HI \longrightarrow$

(3) $C_2H_5OC_2H_5 + Cl_2 \longrightarrow$

(4) $C_2H_5OC_2H_5 \xrightarrow[\text{Red P}]{SOCl_2}$

110. Chromatography is efficient in separating complex mixture of substances. It is based on

(1) absorption of solute

(2) adsorption of solute

(3) hydration of solute

(4) adsorption of solvent

111. Characteristics of s-block elements are:

(A) They are prepared by the electrolysis of their fused salts.

(B) Their cations are diamagnetic.

(C) Elements have low density, good conductor of heat and electricity.

(D) Their oxides are basic in property.

(1) Only D **(2)** A and B

(3) B and D **(4)** A, B, C and D

112. Zeolites are

(1) double salts of B and Al.

(2) double sulphates of alkali metals with Cr^{+3}, Al^{+3}, Fe^{+3}.

(3) double halides of K and Mg.

(4) double silicates of Al and Na.

113. Decreasing order of oxidising power of perhalate ion (XO_4^-) is

(1) $IO_4^- > BrO_4^- > ClO_4^-$

(2) $ClO_4^- > BrO_4^- > IO_4^-$

(3) $BrO_4^- > IO_4^- > ClO_4^-$

(4) $BrO_4^- > ClO_4^- > IO_4^-$

114. Transition metals and their compounds are used as catalysts because

(1) in the powder form, they have large surface area

(2) of presence of free valence electrons

(3) of presence of unpaired d-electrons

(4) all of these

115. Which of the following metals do not form peroxide?

(1) Na **(2)** K **(3)** Ba **(4)** Pb

116. Match the List I compound of silver with List II with colour and select the correct answer using the codes given below the list:

	List I		List II
(A)	Ag_2S	(P)	White
(B)	Ag_2CrO_4	(Q)	Yellow
(C)	Ag_3PO_4	(R)	Black
(D)	AgCNS	(S)	Red
		(T)	Chocolate brown

Codes

	A	B	C	D
(1)	P	Q	R	S
(2)	S	R	Q	T
(3)	R	T	Q	S
(4)	R	S	Q	P

117. Reducing property of formic acid is due to _____ group.

(1) – COOH **(2)** – OH

(3) – CHO **(4)** – H^+

118.

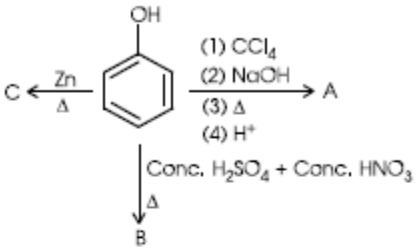

The products A, B and C of the following reaction are respectively

(1) 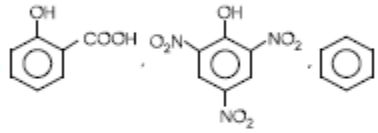

(2) 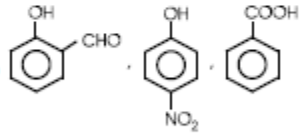

(3) 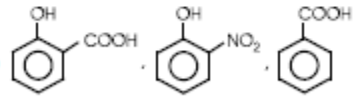

(4) 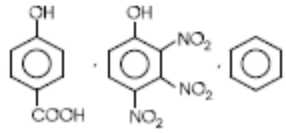

(1) A, B and C **(2)** B, C and A

(3) C, B and A **(4)** B, A and C

119. Fluorine does not form any interhalogen compound as other halogens because it has

(1) low F – F bond energy

(2) maximum electronegativity

(3) no d-orbitals

(4) low electron gain enthalpy

120. Consider the following metallurgical process:

(A) Heating the sulphide ore in blast furnace so that a part of it is converted to oxide and then on further heating in the absence of air, it undergoes reduction to get the metal.

(B) Electrolysing the molten electrolyte with $CaCl_2$ and the metal is got by electrolytic reduction.

(C) The sulphide ore is mixed with aqueous NaCN in presence of air, the aqueous metal complex formed is precipitated by adding zinc powder.

The process used for obtaining sodium, silver and copper respectively are

121. The solubility product (K_{sp}) of CuS, Ag_2S and HgS respectively are 10^{-31}, 10^{-44} and 10^{-54}. The order of their solubility in water will be

(1) $Ag_2S > CuS > HgS$

(2) $Ag_2S > HgS > CuS$

(3) $HgS > Ag_2S > CuS$

(4) $CuS > Ag_2S > HgS$

122. The aqueous solution with the lowest freezing point is

(1) 0.01 m glucose

(2) 0.01 m KCl

(3) 0.01 m $BaCl_2$

(4) 0.01 m $K_4[Fe(CN)_6]$

123. Match the List I with List II and select the correct answer using the codes given below the list:

	List I		List II
(A)	Anomer	(P)	Non-superimposable mirror images
(B)	Enantiomer	(Q)	Stereoisomer that are not mirror images
(C)	Diastereomer	(R)	Stereoisomer that differ at C-1 configuration
(D)	Mesomer	(S)	Cis-trans isomerism
		(T)	Optically inactive chiral compound due to internal compensation

Codes

	A	B	C	D
(1)	R	S	P	T
(2)	R	Q	S	T
(3)	R	P	Q	S
(4)	R	P	Q	T

124. Match the List I with List II and select the correct answer using the codes given below the list:

	List I		List II
(A)	Fibrous protein	(P)	Polypeptide
(B)	Globular protein	(Q)	Peptone
(C)	Conjugated protein	(R)	Keratin
(D)	Derived protein	(S)	Nucleo-protein
		(T)	Albumin

Codes

	A	B	C	D
(1)	R	S	T	Q
(2)	S	R	Q	T
(3)	P	Q	S	T
(4)	R	T	S	Q

125. Zwitter ion is possible in

(A) protein (B) sulphanilic acid

(C) oxalic acid (D) 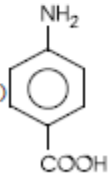

(1) A and B **(2)** B and C

(3) C only **(4)** A and D

English Proficiency and Logical Reasoning

(a) ENGLISH PROFICIENCY

Directions for questions 126 to 128: In each of the following questions, a capitalised word is followed by four words numbered 1 to 4. Choose the word that is most opposite to the meaning of the capitalised word and mark your answer in the appropriate place in your answer sheet.

126. SCINTILLA

(1) Unscientific

(2) Huge quantity

(3) Mealy-mouthed

(4) Unpromising

127. KNAVE

(1) Honest **(2)** Ignorant

(3) Timid **(4)** Belligerant

128. APOCRYPHAL

(1) Confusing **(2)** Modern

(3) True **(4)** Unsophisticated

Directions for questions 129 to 133: Each question below has a word capitalised followed by four words or phrases numbered 1 to 4. Choose the word that has nearly the same meaning as the capitalised word.

129. ENSCONCE

(1) to surround

(2) to promote

(3) to honour

(4) to settle comfortably

130. INGRATIATE

(1) to regret

(2) to provoke

(3) to place oneself in a favourable position

(4) to feel delighted

131. AUGURY

(1) Dispute

(2) Altar

(3) Place of refuge

(4) Omen

132. TRANSGRESS

(1) to take loan

(2) to go beyond the limit

(3) to discuss at length

(4) to show a clean pair of heels

133. FERRET OUT

(1) to search **(2)** to trap

(3) to hide **(4)** to flee

Directions for questions 134 to 136: Each of the following sentence has a mistake in grammar usage or idiom. Each sentence is broken up into four parts sequentially 1, 2, 3 and 4. Choose the part that has an error and mark accordingly.

134. (1) It is stupid to go

(2) to the expense of taking

(3) music lessons

(4) if you never practice

135. (1) You will find

(2) if difficult

(3) to explain of your use

(4) of such offensive language

136. (1) Because of the

(2) extenuating circumstances

(3) the court acquitted him

(4) out of the crime

Directions for questions 137 and 138: Each sentence below has a blank space indicating that something has been left out. Following each sentence four words are given. Choose the word that makes the sentence meaningful.

137. John was so good at mathematics that his friends considered him to be a _____.

(1) Profligate **(2)** Prodigy

(3) Prodigal **(4)** Primeval

138. His _____ of the topic was so good that students had few doubts to raise at the end.

(1) exposition **(2)** picturisation

(3) clarity **(4)** exposure

Directions for questions 139 and 140: Choose from among the alternatives given, the word which will substitute the underlined expression in each of the following questions and mark the same in your answer sheet.

139. Though badly wounded he clung to his life with <u>firm determination.</u>

(1) tendency **(2)** tenacity

(3) sustenance **(4)** absteation

140. He started the fight without being incited by anger.

(1) abjected **(2)** improvised

(3) provoked **(4)** poverished

(b) LOGICAL REASONING

Directions for questions 141 to 144: In each of the following questions a pair of words with certain relationship between them is given followed by four pairs numbered 1 to 4. Select the pair wherein the words have closest relationship to the original pair.

141. DRIVER : DRIVING ::

(1) Carpenter : Wood

(2) Garden : Plants

(3) Counsellor : Counselling

(4) Psychologist : Teaching

142. WATER : SWIM ::

(1) Graze : Grass

(2) Plan : Implement

(3) Ground : Play

(4) Knot : Tie

143. CANVAS : PAINTER ::

(1) Leather : Shoe

(2) Chisel : Wood

(3) Hammer : Carpenter

(4) Marble : Sculptor

144. ELEVATED : EXALTED ::

(1) Promoted : Excellence

(2) Purified : Hygienic

(3) Dirty : Filthy

(4) Disorderly : Unfaithful

Directions for questions 145 to 147: In each question you find a set of sentences arranged in a haphazard way. Choose the correct arrangement of sentences as indicated by the number to make a coherent paragraph.

145. A. Galileo saw, too, that all the planets, including the earth, travel round the sun.

B. On the sun he saw dark spots that moved slowly across its surface; and this proved that the sun, like the earth, spins round itself.

C. Galileo made many important scientific discoveries, and from the year 1609 onwards, he was the maker of the first telescope.

D. With these he studied the heavens, and there he saw many wonderful things that men had never seen before.

E. He studied at Pisa University and became a professor of Mathematics there, and afterwards at Padua.

F. The man who is described as "the first truly modern scientist" was an Italian astronomer Galileo Galilei, who was born in Pisa, in the year 1564

(1) BDEAFC **(2)** FEDCBA

(3) BEDCAF **(4)** BEACDF

146. A. To be able to integrate socially and excel in great Indian marketplace, it makes good sense to be conversant with regional languages other than just ones mother tongue.

B. A willingness to adopt and adapt to another language will enrich the individual.

C. Indeed, most urban Indians are bilingual and speak a smattering of at least a third language.

D. Migration to where opportunity beckons is the order of the day and Indians are constantly shifting base within the country.

E. In the 21st century marketplace, languages are the new bargaining chips.

F. While English must be actively promoted, it would be foolhardy to let regional languages fall off the radar.

(1) FBADCE **(2)** EFBCAD

(3) DEAFBC **(4)** DBCEAF

147. A. The other two south Asian contenders for the worlds most coveted literary prize were Indira Sinha for "Animals People" and Mohsin Hamid for "The Reluctant Fundamentalist".

B. Nobody was more surprised than the 45 year old another herself.

C. The choice raised eyebrows and prompted praise for the jury's bold move though there was a lack of happy unenimity.

D. The judges hailed it as a "powerful" and unflinching study of a grieving dysfunctional family.

E. She won an award of £ 50,000 for her novel "The gathering".

F. Irish writer Anne Enright was declared the surprise winner of 'the Man Booker Prize'.

(1) ABCEFD **(2)** FBECAD

(3) FEDCBA **(4)** DACFBE

Directions for question 148: The question contains six statements followed by four sets of combinations of three. Choose the set in which the statements are logically related.

148. A. All cups are saucers

B. All pots are cups.

C. All pots are saucers.

D. All saucers are cups.

E. Some cups are pots.

F. Some saucers are pots.

(1) CEA **(2)** CEF **(3)** ADE **(4)** BAE

149.

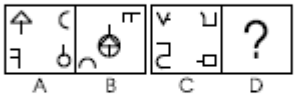

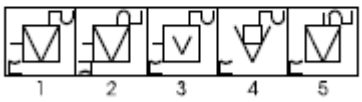

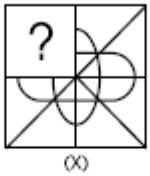

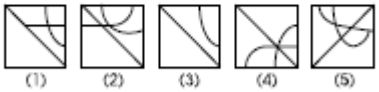

Complete the following series by choosing the right alternative.

150. Choose the figure from the five alternatives 1, 2, 3, 4 and 5 will fit into the box? of the figure marked X